CCM6PLUS

Name: _____

Find the GCF of each set of numbers.

1) **54,144**

2) **143,169**

3) **180,210**

4) **48,80,128**

Find the LCM of each set of numbers.

1) **15,27**

2) **8,14,20**

3) **5,12,15**

4) **8,25**